Name:_____ Date:_____

TELLING THE TIME EXERCISE

WHAT TIME IS IT?

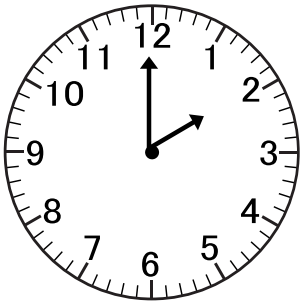

1. _____

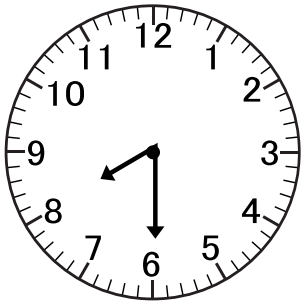

2. _____

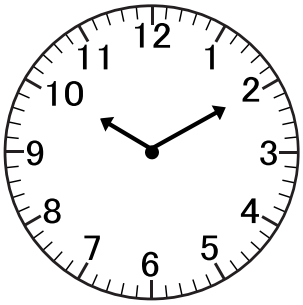

3. _____

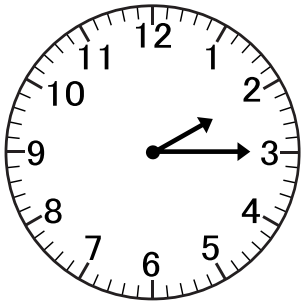

4. _____

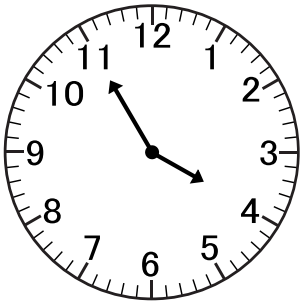

5. _____

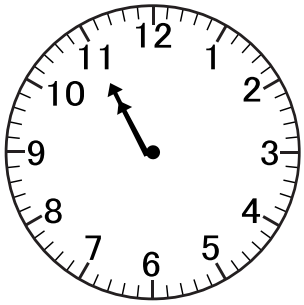

6. _____

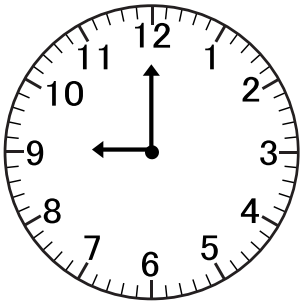

7. _____

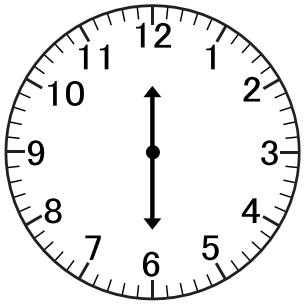

8. _____

Look at the given digital times and draw the hour and minute hands on the blank clock faces to match each time.

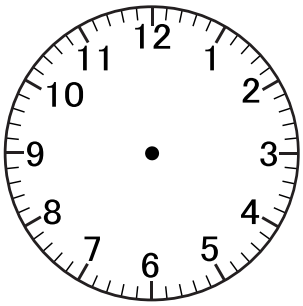

9. 9:35

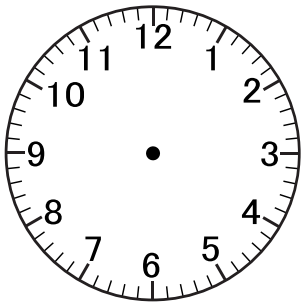

10. 6:30

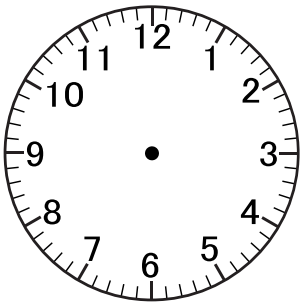

11. 12:05

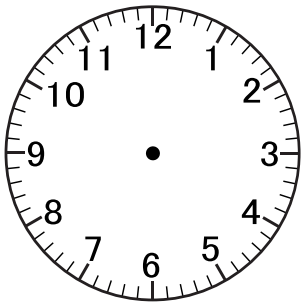

12. 2:35